Name : _____ Date: _____

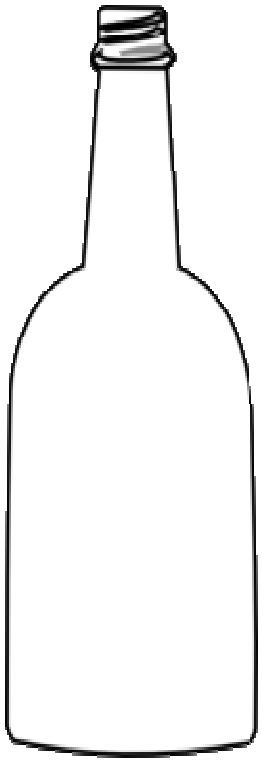

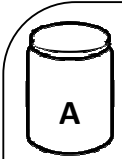

How many of each of the containers A, B, C, D and E are needed to fill the larger container?

Estimate: ☐ pots

☐ pots

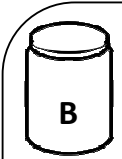

Estimate: ☐ pots

☐ pots

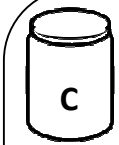

Estimate: ☐ pots

☐ pots

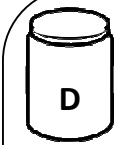

Estimate: ☐ pots

☐ pots

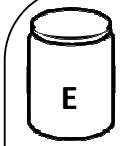

Estimate: ☐ pots

☐ pots