Minutes

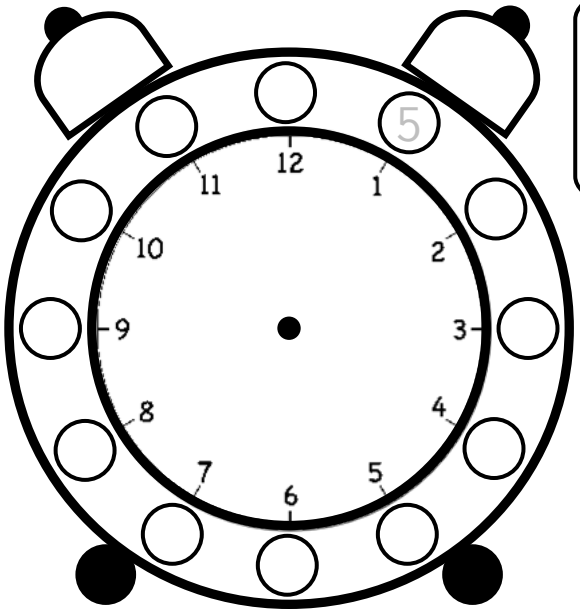

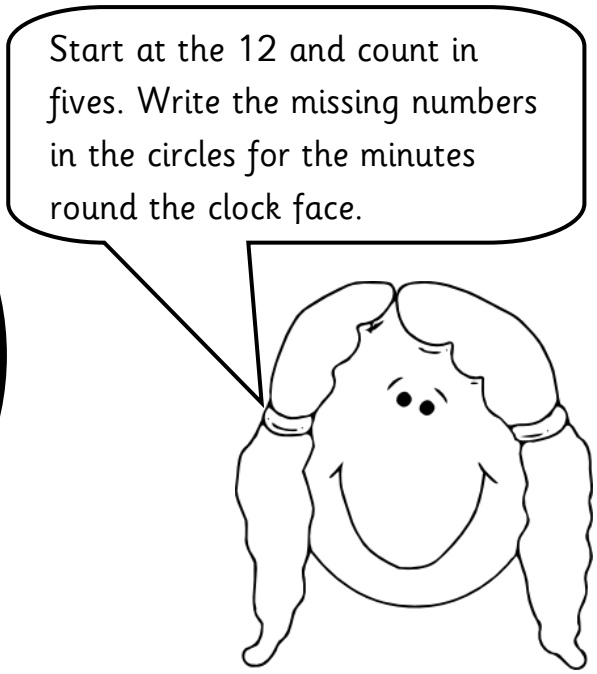

How many minutes pass when the minute hand makes a full turn around the clock?____ minutes.

This clock shows half past 4 which is also

____ minutes past ____.

What was the time 10 minutes earlier?

____ past ____.

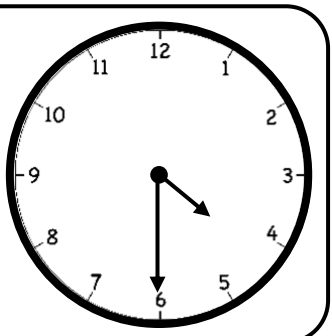

This clock shows ____ minutes past ____

which is also _____ past ___ .

What time will it be in 10 minutes?

____ minutes _____.

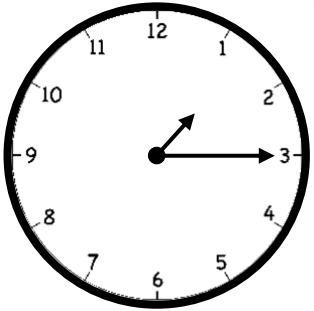

This clock shows ____ minutes to ____

which is also _____ to ___.

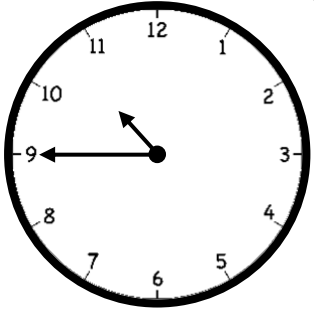

What time will it be in 10 minutes?

_____.