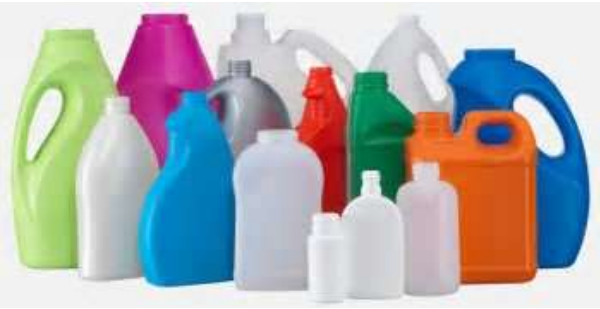

Draw the containers in order of **capacity**.

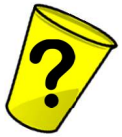

How many cups does each container hold?

Smallest Capacity → Largest Capacity

___ cups	___ cups	___ cups	___ cups