Matchstick shapes

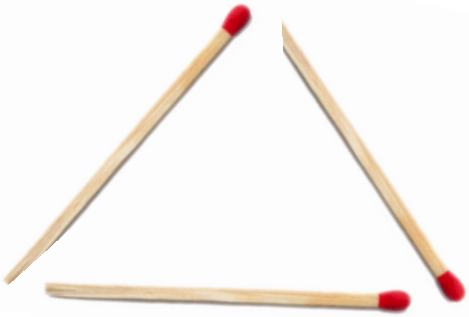

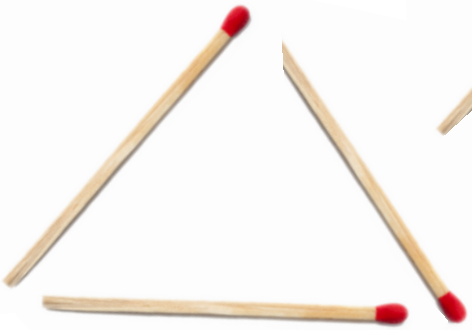

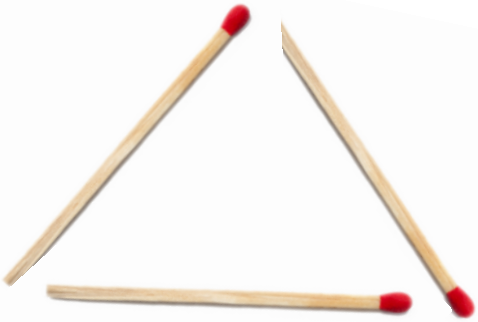

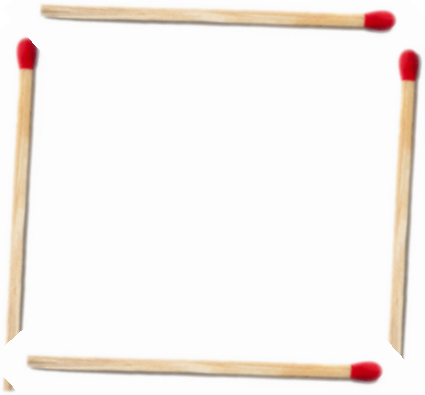

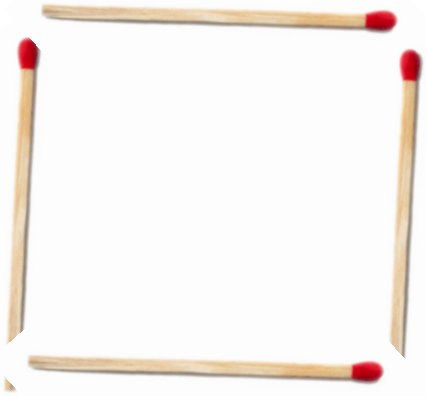

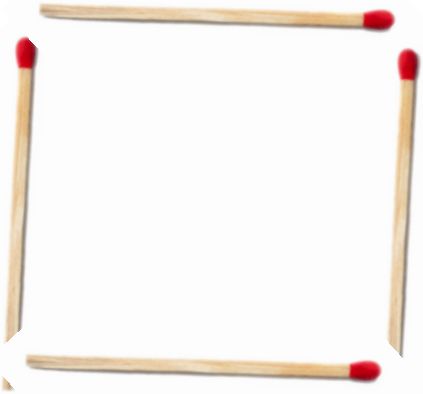

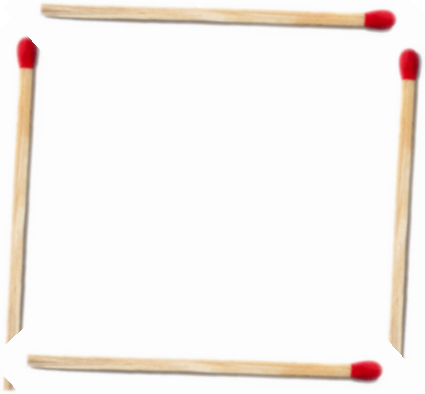

Combination 1

Matchstick shapes

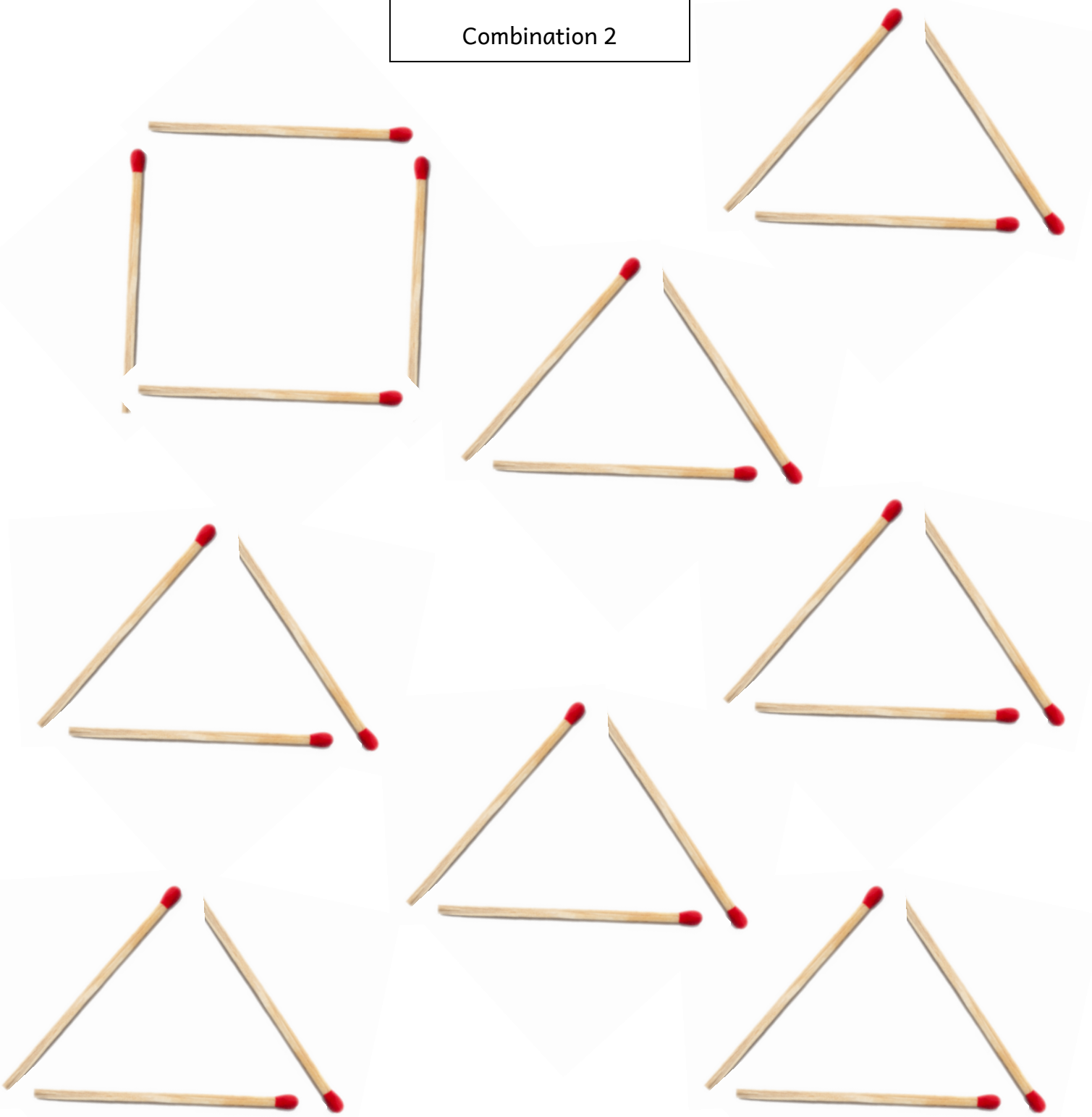

Combination 2

2D shape Puzzles

Make a row of three 2D shapes.

- The first and the second shapes have a total of 5 sides.
- The second and third shapes have a total of 7 sides.
- The first and the last shape have a total of 4 sides.

Draw or stick the corresponding 2D Shapes in the correct order.

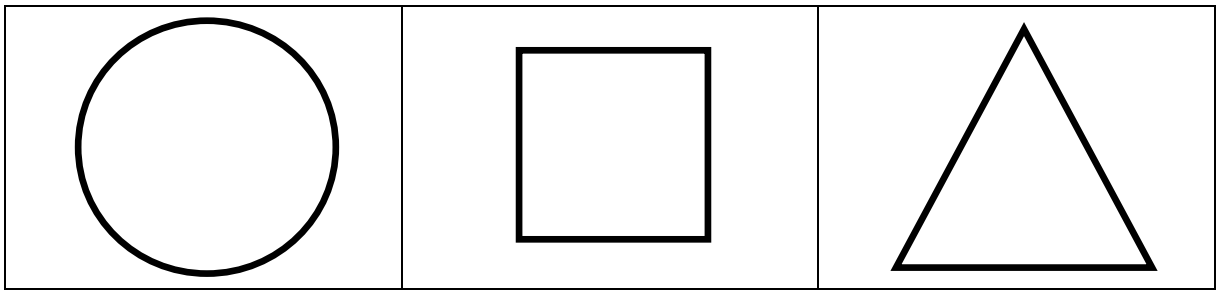

OR

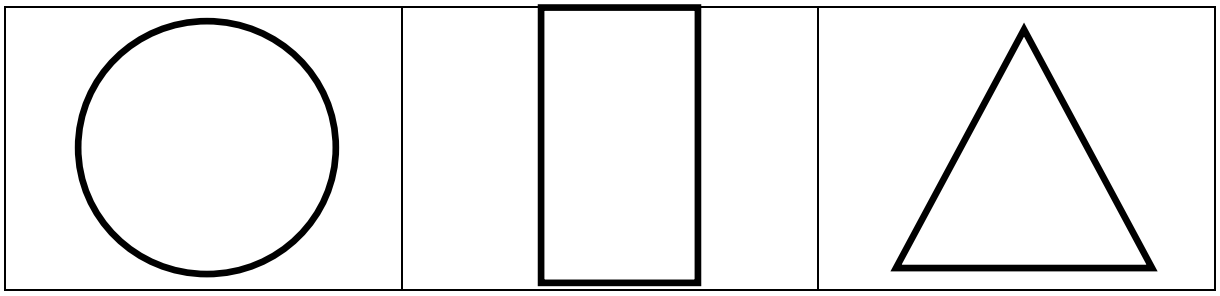

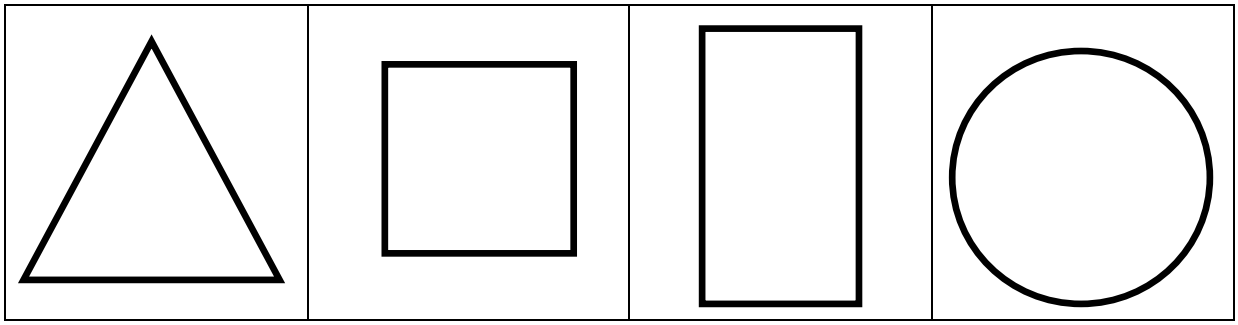

Make a row of four 2D shapes.

- The first and the second shapes have a total of 7 sides.
- The second and third shapes have a total of 8 sides.
- The third and fourth shapes have a total of 5 sides.
- The first and the last shape have a total of 4 sides.
- The rectangle is **between** the square and the circle.

Draw or stick the four 2D shapes in the correct order to match the clues

Tangram Challenge

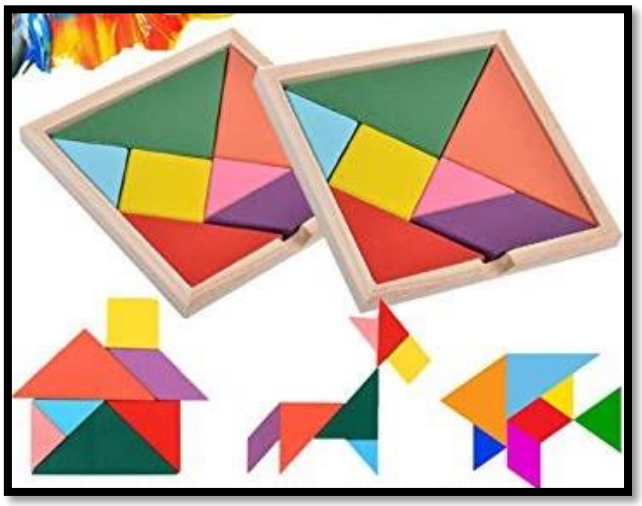

What is a Tangram?

A puzzle made up of 7 shapes which can be arranged to form another shape.

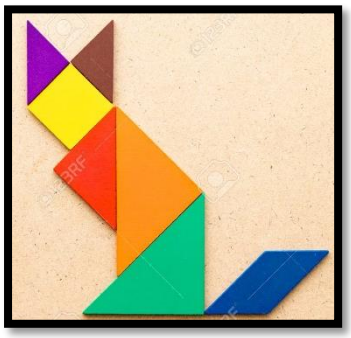

Tangram Challenges:

1. Use 2 tangram pieces to create a Square.
2. Use 3 tangram pieces to create a Square.
3. Use 4 tangram pieces to create a Square.
4. Use 3 tangram pieces to create a Triangle.
5. Be creative and create your own design using tangram pieces.

Tangram Challenge answers

1.

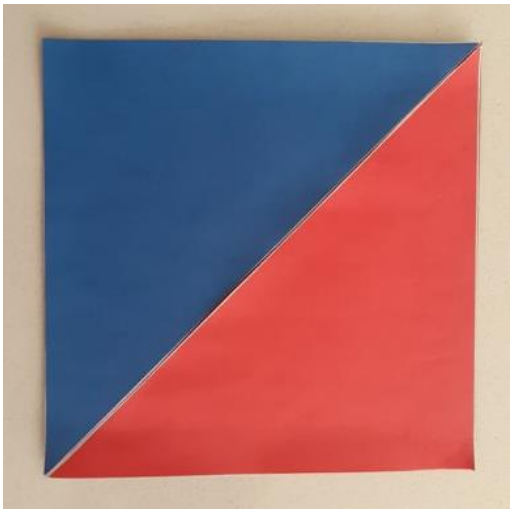

2.

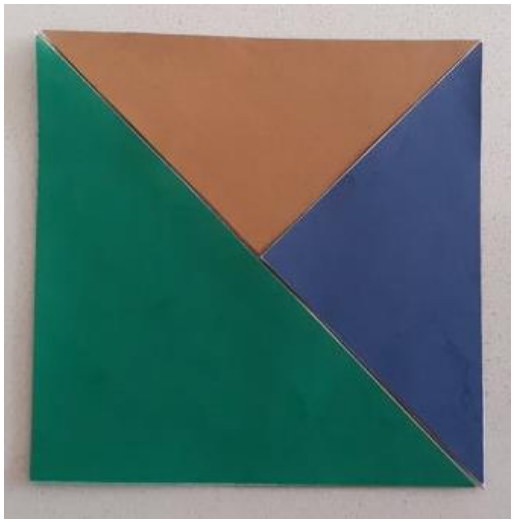

3.

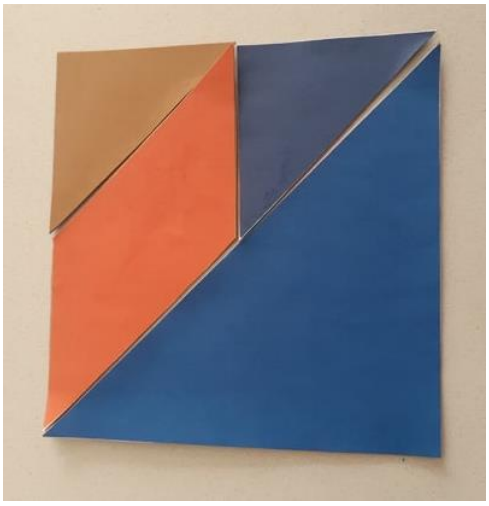

or

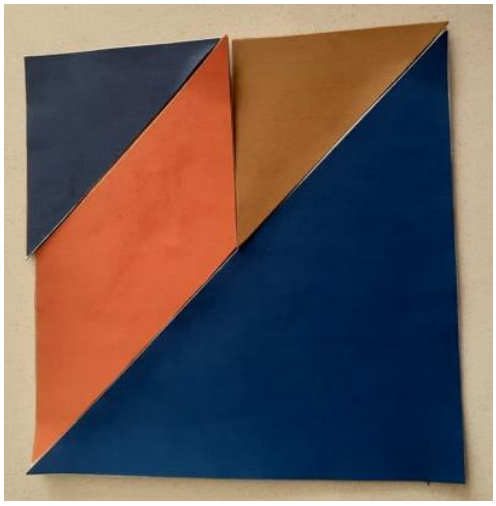

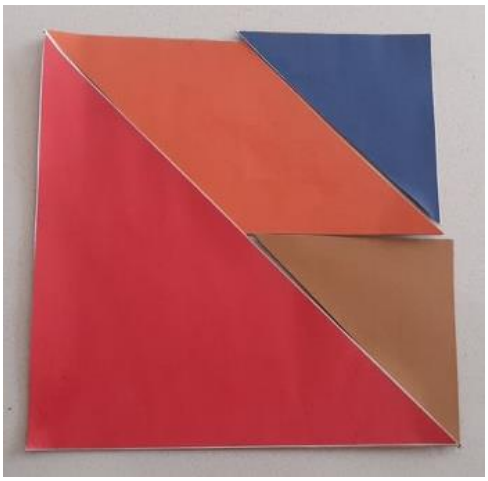

or

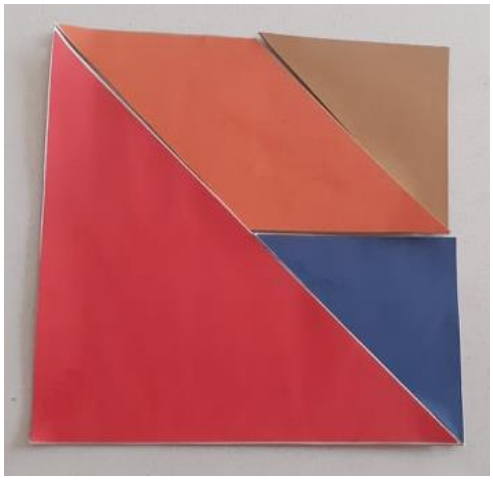

4.

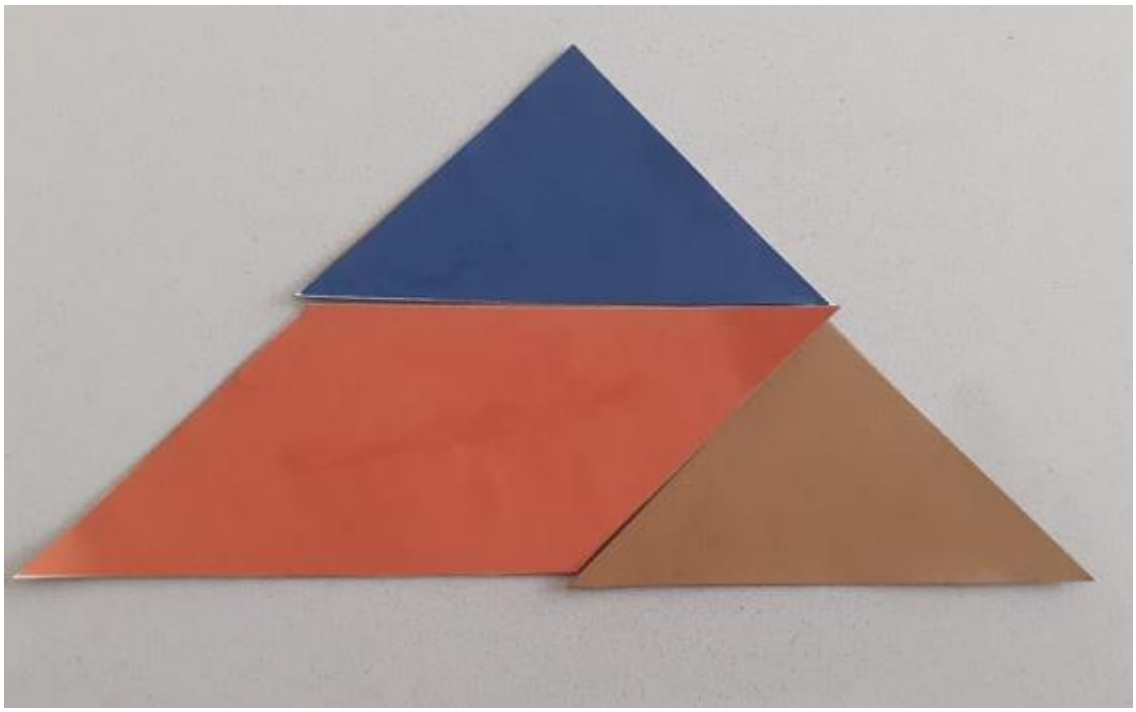

or

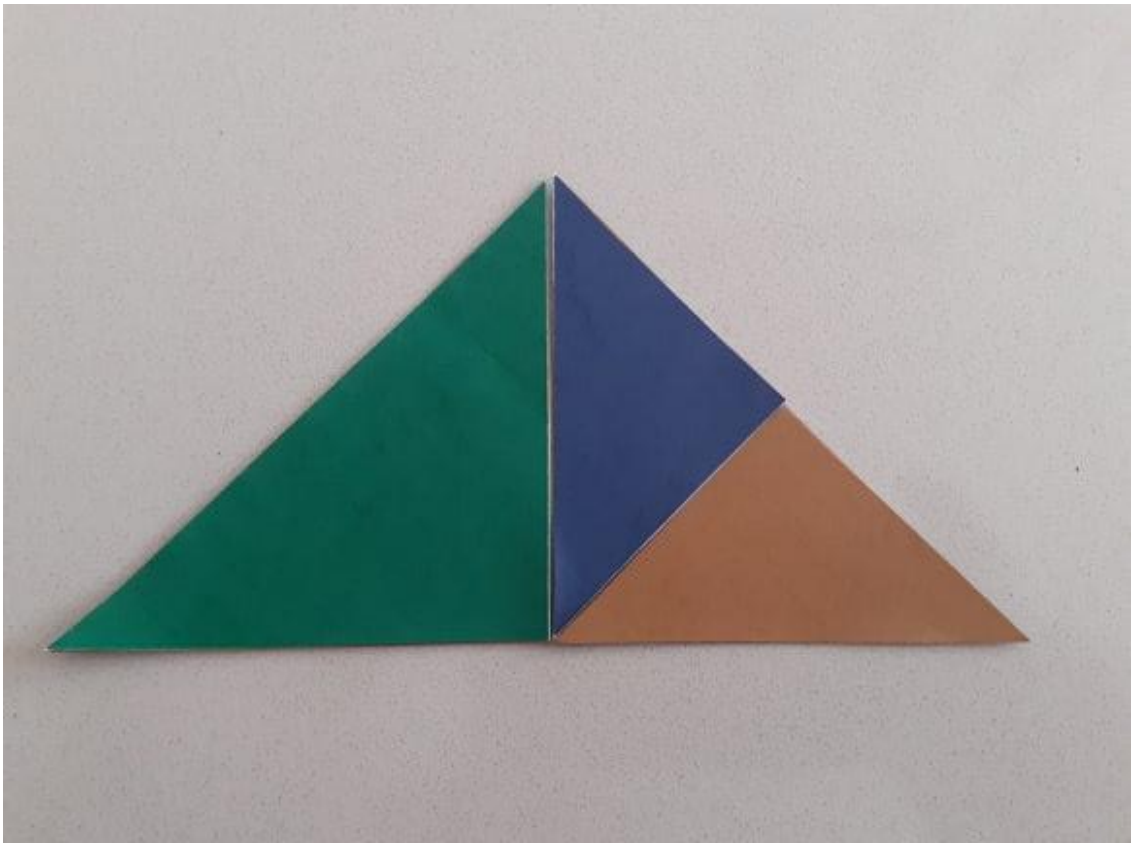