Fill in Data

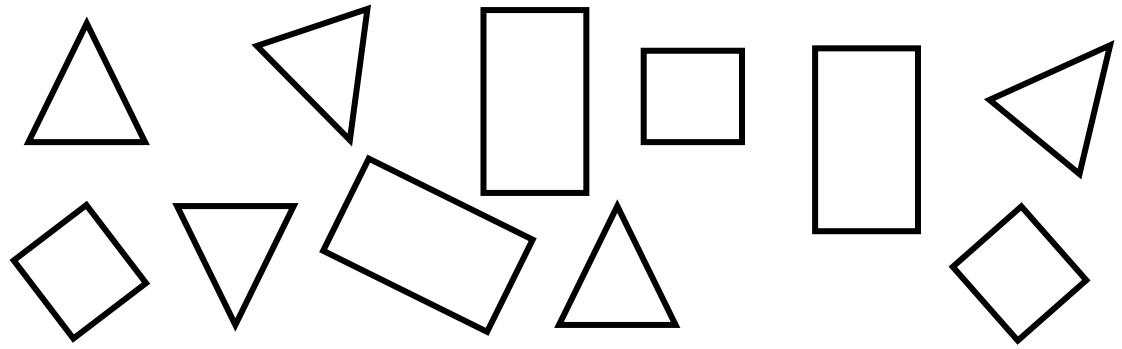

Colour a box for every shape and fill in the total.

Shape	Sort out these shapes.								Total
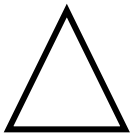 triangle									
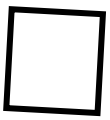 square									
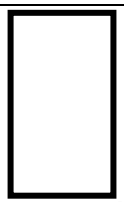 rectangle									

Which shape has the **most** coloured boxes?

Which shape has the **least** coloured boxes?

What is the **total** number of shapes?

How did you get your answer?

Explain.